SATURDAY ACTIVITIES

USBORNE

Birthday money

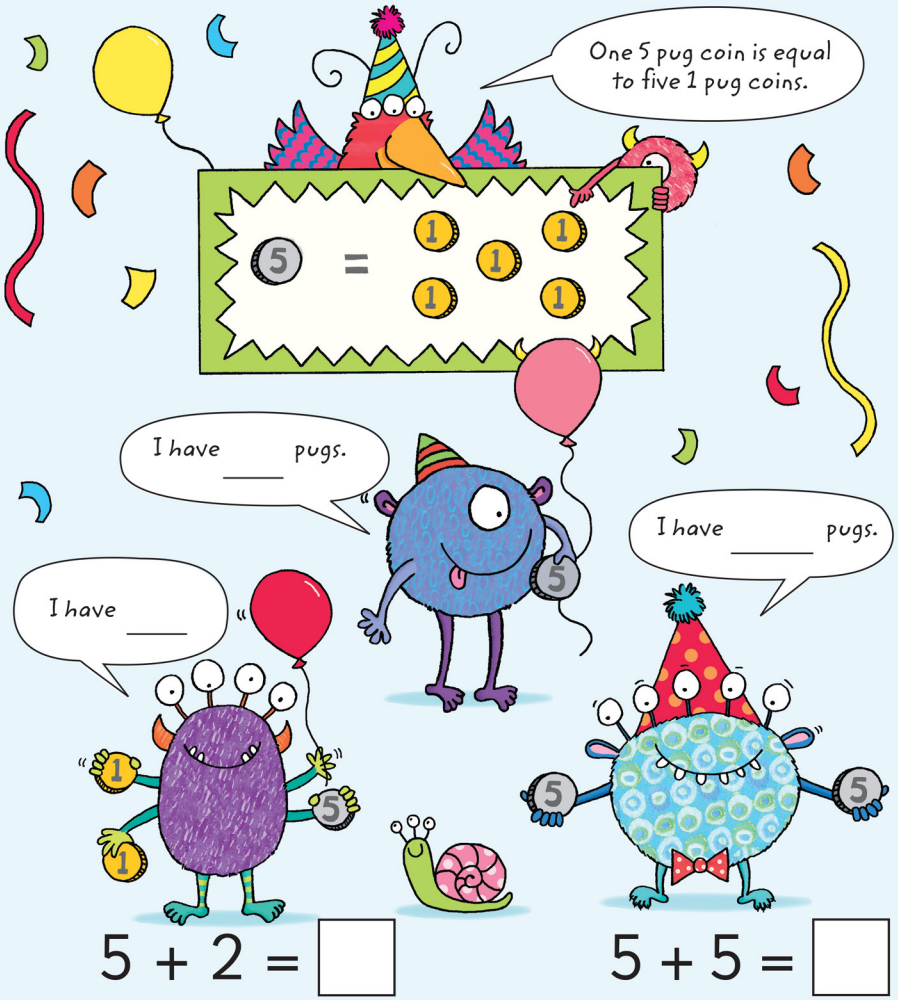

Can you help these monsters count their birthday money?
Some have 1 pug coins, some have 5 pug coins, and some have both.

5 + 2 = ☐

5 + 5 = ☐

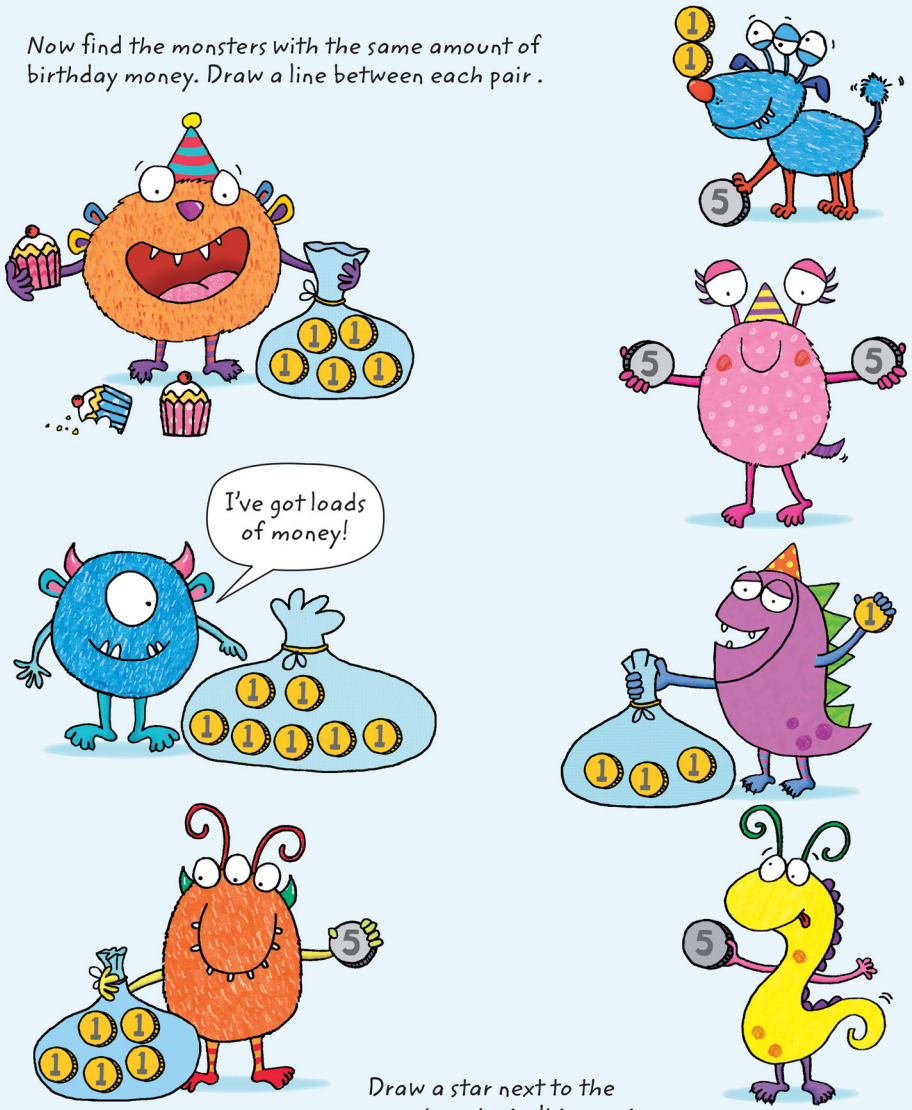

Now find the monsters with the same amount of birthday money. Draw a line between each pair .

Draw a star next to the monster who isn't in a pair.