42

Missing symbol

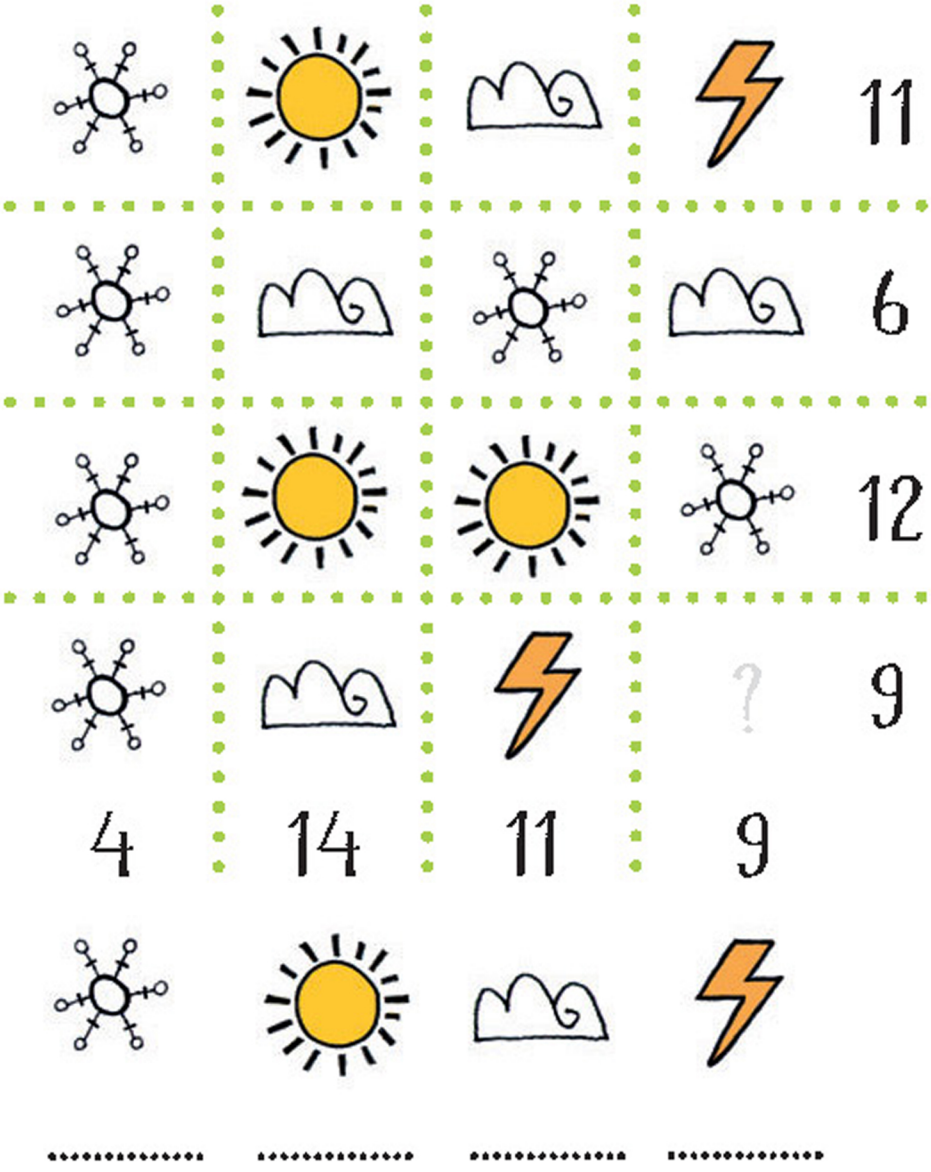

Each of the weather symbols below stands for a number. Look at the totals of the rows and columns to figure out what each symbol is worth, and doodle in the missing one.

© Usborne Publishing Limited, 2023