HIKING AND BIKING

Happy hiker

Help the hiker find his way through the forest back to his log cabin.

Brave bikers

Three mountain bikers have just finished a race, but who won? Look at how many points each obstacle is worth, then add up the points along each route. The biker with the fewest points won the race.

Mud = 3

Fallen tree = 4

Jump = -1

START

A.

B.

C.

Biker ..... won, with ..... points.

Mountain bikes

Fill in these mountain bikes.

Triplets puzzle

Triplets Brad, Chad and Tad are setting off on a hike. Spot and draw around one thing that's different about each of them.

Can you spot an abandoned bike somewhere on these two pages?

©Usborne Publishing 2022

Usborne Activities

Taken from **Travel Activity Book** • Find more like this at usborne.com/activities-for-kids

USBORNE